Reliable INSTITUTE
Unleashing Potential

JEE MAIN 2021

PAPER-1 (B.E. / B.TECH)

QUESTIONS & SOLUTIONS

Reproduced from Memory Retention

16 March, 2021 SHIFT-1

09:00 am to 12 Noon

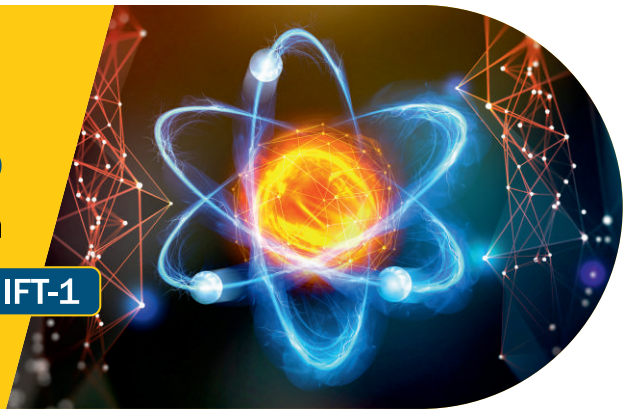

Duration : 3 Hours Max. Marks : 300

SUBJECT - PHYSICS

JEE (MAIN) FEB 2021 RESULT

Legacy of producing
Best Results Proved again

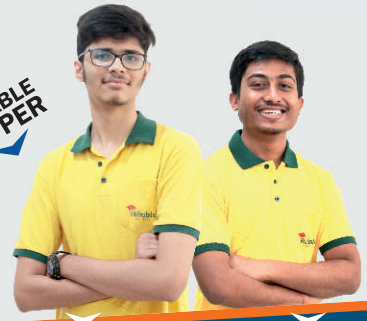

100%tile in MATHS
PRANAV JAIN
Roll No. : 20771421
99.993%tile Overall

100%tile in MATHS & PHYSICS
KHUSHAGRA GUPTA
Roll No. : 20975433

RESULT HIGHLIGHTS

21 Students Secured 100%tile in Maths / Physics

138 students secured above 99%tile (Overall)

All are from **KOTA CLASSROOM** only

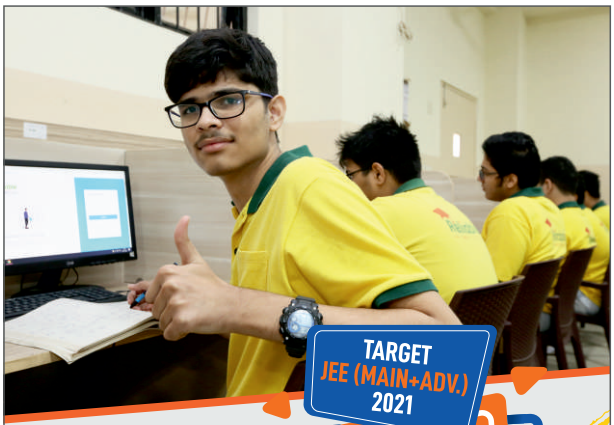

TARGET JEE (MAIN+ADV.) 2021

SHAKTI
COMPACT COURSE
for XII passed students

Course Duration 250+ Hrs

Starting from 22nd MAR 2021

Course will be available in both Offline & Online mode

A-10, Road No.1, IPIA, Kota-324005 (Rajasthan), India
Tel. : +91-744-2665544 I Website : www.reliablekota.com I E-mail : info@reliablekota.com

JEE-MAIN 2021 (16 MARCH ATTEMPT) SHIFT-1

PHYSICS

1. Relation between energy density of electric field (U_E) and magnetic field (U_B) will be:

(1) $U_E > U_B$ (2) $U_E < U_B$ (3) $U_E = U_B$ (4) $U_E \neq U_B$

Ans. **(3)**

Sol. Average energy density of electric field and magnetic field are same.

2. Relation between voltage, current and resistance is given by $R = \frac{V}{I}$. Measured value of voltage (50 $\pm$2) volt, measured value of current is (20 $\pm$.2)A. Percentage error in resistance measurement is.:

Ans. **5**

Sol. $R = \frac{V}{I}$

$\ell nR = \ell nv - \ell nI$

$\left.\frac{\Delta R}{R}\right|_{max} = \frac{\Delta v}{v} + \frac{\Delta I}{I}$

% Error = $\left(\frac{2}{50} + \frac{.2}{20}\right) \times 100$

= (.04+.01) × 100

= .05 × 100 = 5%

3. Work and heat are:

(1) Path function (2) Point function

(3) Extensive function (4) Intensive function

Ans. **(1)**

Sol. Path function

4.

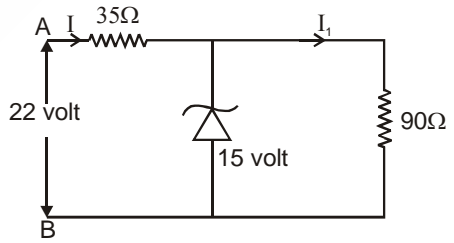

If power through diode is P then write value of 10 P.

Ans. 5

Sol. Voltage across 35Ω is 22 – 15 = 7 volt

V = IR

7 = I (35)

$I = \frac{1}{5}$ Amp

Current (I_1) in 90Ω = $\frac{15}{90} = \frac{1}{6}$ Amp

So current in Zener diode = $\frac{1}{5} - \frac{1}{6} = \frac{6-5}{30} = \frac{1}{30}$ Amp

Power = VI = 15 × $\frac{1}{30} = \frac{1}{2}$ watt

10P = $10 \times \frac{1}{2}$ = 5 watt

5. A simple pendulum attached to ceiling of lift has time period T when lift is at rest. Find its time period of lift if it starts accelerating upwards with acceleration g/2?

(1) $\sqrt{\frac{2}{3}}T$ (2) $\frac{\sqrt{2}}{3}T$ (3) $\frac{2}{\sqrt{3}}T$ (4) $\frac{T}{3}$

Ans. (1)

Sol. $T = 2\pi\sqrt{\frac{\ell}{g}}$

$T' = 2\pi\sqrt{\frac{\ell}{g+\frac{g}{2}}}$ $\therefore \frac{T'}{T} = \sqrt{\frac{g}{\frac{3g}{2}}}$

$T' = T\sqrt{\frac{2}{3}}$

6.

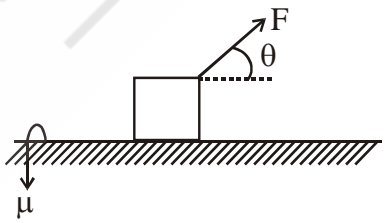

Find acceleration of block:

(1) $\frac{F}{m}\cos\theta - \mu\left(g - \frac{F\sin\theta}{m}\right)$ (2) $\frac{F}{m}\cos\theta - \mu\left(g + \frac{F\sin\theta}{m}\right)$

(3) $\frac{F}{m}\cos\theta - \mu\left(g - \frac{F\sin\theta}{2}\right)$ (4) $\frac{F}{m}\cos\theta - \mu g$

Ans. (1)

Sol.

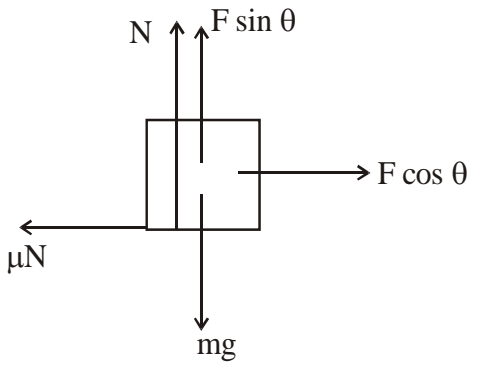

$$a = \frac{F\cos\theta - \mu(mg - F\sin\theta)}{m}$$

$$a = \frac{F}{m}\cos\theta - \mu\left(g - \frac{F\sin\theta}{m}\right)$$

7. In photoelectric effect stopping potential for electromagnetic radiations depends on

(1) Amplitude (2) Intensity

(3) Phase (4) Frequency

Ans. **(4)**

8.

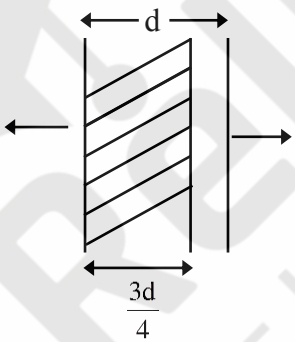

If a capacitor C_0 has plate area A and distance between plates is 'd'. Now a dielectric of dielectric constant 'k' is placed between capacitor as shown in figure. Find new capacitance :

(1) $\frac{4kC_0}{(k+3)}$ (2) $\frac{3kC_0}{(k+4)}$ (3) $\frac{(k+3)C_0}{4k}$ (4) $\frac{3k\,C_0}{(k+4)}$

Ans. **(1)**

Sol. $C_0 = \frac{\epsilon_0 A}{d}$

$$C_{eq} = \frac{C_1C_2}{C_1+C_2} = \frac{\frac{k\epsilon_0 A}{3\frac{d}{4}} \times \frac{\epsilon_0 A}{\frac{d}{4}}}{\frac{k\epsilon_0 A}{3\frac{d}{4}} + \frac{\epsilon_0 A}{\frac{d}{4}}} = \frac{\frac{k\epsilon_0 A \times 16}{3d}}{\left(\frac{k}{3}+1\right)\times 4} = \frac{4k\epsilon_0 A}{d(k+3)} = \frac{4kC_0}{(k+3)}$$

9.

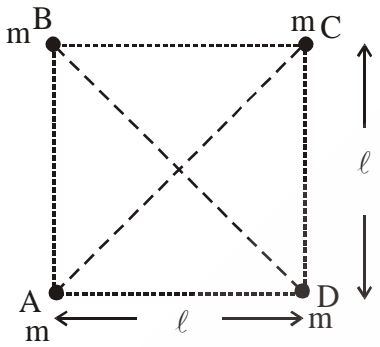

Four small balls are placed at the corner of a square of length ℓ. Evaluate MOI of system about a line passing through A and parallel to BD.

(1) $\sqrt{3}m\ell$ (2) $3\ m\ell^2$ (3) $2\ m\ell^2$ (4) $m\ell^2$

Ans. (2)

Sol. $I = 2\ m\left(\frac{\ell}{\sqrt{2}}\right)^2 + m\left(\sqrt{2}\ell\right)^2$

$\frac{2m\ell^2}{2} + 2m\ell^2$

$3m\ell^2$

10. Three gases O_2, N_2 and Co_2 having masses 16g, 28g and 44g respectively are filled in a container of volume V. Evaluate total pressure if temperature of the gases is T.

(1) $\frac{3}{2}\frac{RT}{V}$ (2) $\frac{RT}{V}$ (3) $\frac{2}{5}\frac{RT}{V}$ (4) $\frac{5}{2}\frac{RT}{V}$

Ans. (4)

Sol. $PV = \left(\frac{16}{32} + \frac{28}{28} + \frac{44}{44}\right)RT$

$P = \frac{5}{2}\frac{RT}{V}$

11.

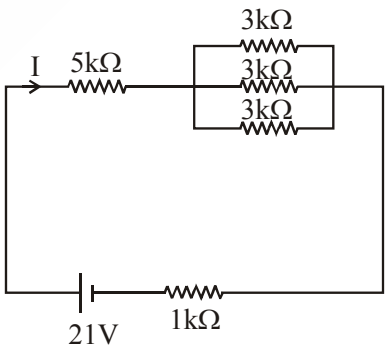

Current through 5kΩ is x mA Find x?

Ans. 3mA

Sol. $i = \frac{21}{R_{eq}} = \frac{21}{7\times10^3} = 3 \times 10^{-3} = 3mA$

12.

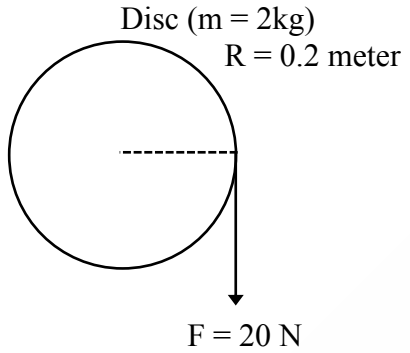

Disc (m = 2kg)

R = 0.2 meter

Disc is initially at rest. Find the number of revolution completed in achieving angular speed 50 rad/sec.

Ans. **2**

Sol. Given 1 revolution = 6.528 radian

Mass of disc = 20 kg

Radius = 0.2 meter

$\tau = I\alpha$

F.R. = $I\alpha$

$20 \times 0.2 = \frac{2\times0.2\times0.2\times\alpha}{2}$

$\alpha = 100$ rad/s^2

$\omega^2 = \omega_0^2 + 2\alpha\theta$

$(50)^2 = 2 \times 100 \times \theta$

$\theta = 12.5$ rad

$N = \frac{12.5}{2\pi} \approx 2$ turns

13. An antenna of length 25 m is mounted on top of a building of height 75 m. Then the maximum wavelength of the transmission signal is close to :

(1) 100 m (2) 200 m (3) 300 m (4) 400 m

Ans. **(1)**

Sol. Length of antenna $\geq \frac{\lambda}{4}$

$\lambda \leq 4 \times 25$

$\lambda \leq 100$ m.

14.

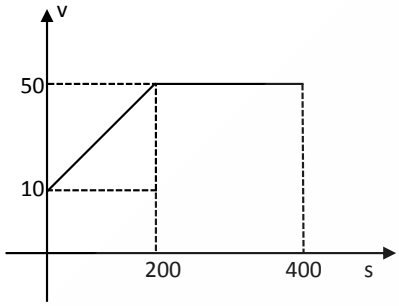

A particle undergoing rectilinear motion has its velocity vs distance travelled as shown below.

Draw its acceleration vs distance graph?

(1)
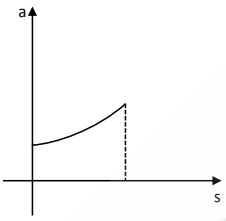

(2)
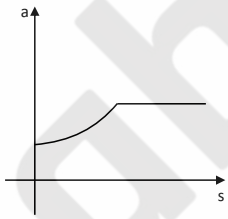

(3)
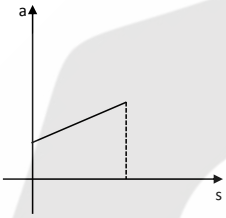

(4)
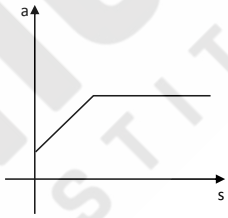

Ans. **(3)**

Sol. In interval, 0 to 200m,

$v = \frac{15}{5} + 10$

15.

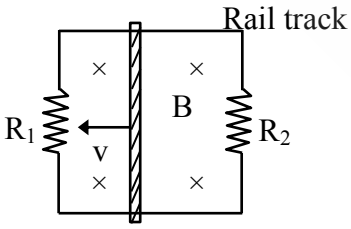

If a resistance less rod is moving with constant velocity v in a constant magnetic field. Then direction of current I_1 and I_2 in resistance R_1 and R_2 respectively is :

(1) $I_1 \rightarrow$ clockwise, $I_2 \rightarrow$ Anticlockwise

(2) $I_1 \rightarrow$ Anticlockwise, $I_2 \rightarrow$ Clockwise

(3) I_1 and I_2 both clockwise

(4) I_1 and I_2 both Anticlockwise

Ans. (1)

Sol.

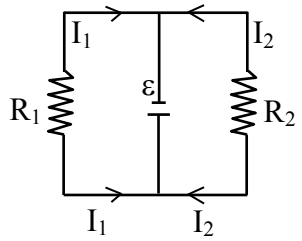

16.

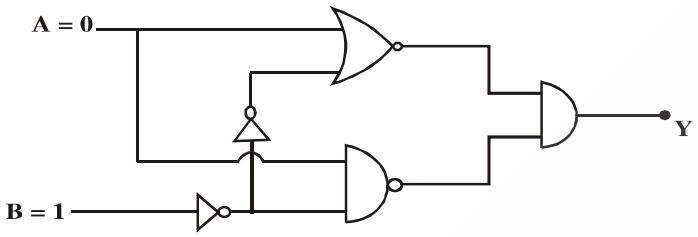

Find output Y ?

Ans. 0

Sol. Theoretical.

17.

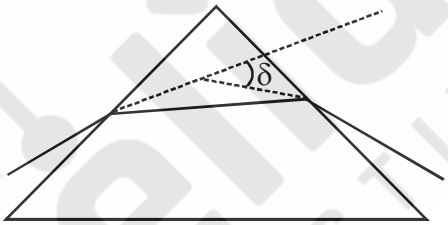

In a given Isosceles prism for minimum deviation, which of the following statements are true.

Statement (A) : Ray in the prism is parallel to the base

Statement (B) : Incident Ray & Emergent Ray are symmetric

Statement (C) : $\angle I = \angle E$

Statement (D) : $\angle I = 2\angle E$

(1) B & C are true

(2) D is true

(3) A, B, C are true

(4) A, D are true

Ans. (3)

Sol. Theoretical

18. In the circuit shown in figure input source is periodic and its wave form is

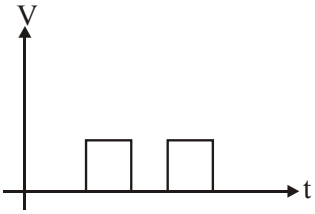

Find the reading of cathode ray oscilloscope (CRO) is

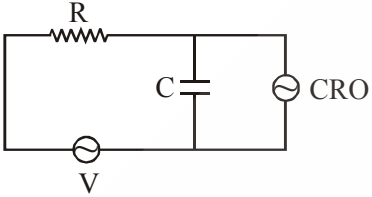

(1)
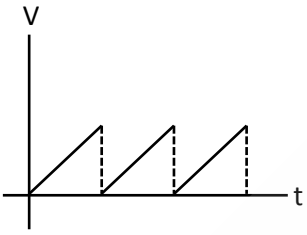

(2)
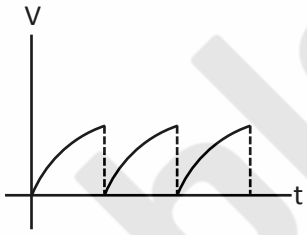

(3)
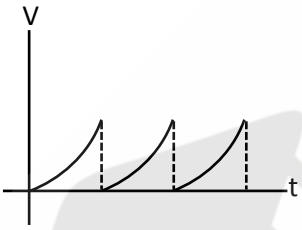

(4)
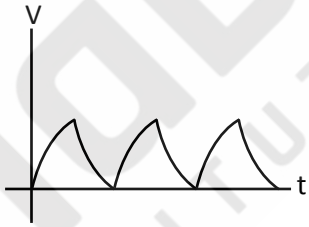

Ans. **(4)**

Sol.
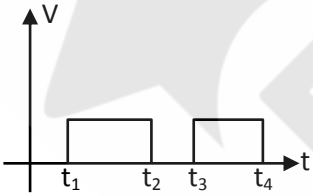

for $t_1 - t_2$ charging graph graph

for $t_2 - t_3$ discharging graph

19. In YDSE D = 10 m, d = 1 mm and fringe width of interference pattern is 0.6 nm evaluate λ(in nm)

Ans. 600

Sol. $0.6 \times 10^{-3} = \frac{10 \times \lambda}{10^{-3}}$

$\lambda = 0.6 \times 10^{-7}$ m

$= 600 \times 10^{-9}$ m

$= 600$ nm

20. A bar magnet of length 14 cm is placed along N-S direction with north of magnetic along north direction. If horizontal component of earth magnetic field is 0.4 G. If at distance 18 cm from centre of magnet a null point is located. Then magnetic moment of magnet is :

(1) 2.88 Am^2 (2) 1.88 Am^2 (3) 4.88 Am^2 (4) 3.88 Am^2

Ans. **(1)**

Sol.

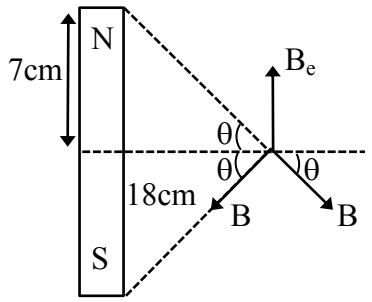

$B_e = 2B \sin\theta$

$B_e = \frac{2\times\mu_0}{4\pi}\frac{m}{r^2}\times\frac{7\times10^{-2}}{r}$

$= 0.4 \times 10^{-4}$

$M = m \times 14 \times 10^{-2} = 0.4 \times 10^3\ r^3$

$= 2.88\ Am^2$

21. A particle of mass rotates in a circle which has a vertical boundary of radius 0.2 meter, rotating in horizontal plane. Mass of the block is 200 gram. It takes 40 second in one complete revolution. Find the normal force on block.

(1) 9.8×10^{-4} N (2) 9.8×10^{-2} N (3) 9.8 N (4) 9.8×10^2 N

Ans. (1)

Sol. $N = m\omega^2 R$

$= (0.2)\left[\frac{4\pi^2}{T^2}\right](R)$

$= (0.2)\ \frac{4(9.8)}{1600}(0.2)$

$= 9.8 \times 10^{-4}$ N

22. A particle of mass $m_1 = m$ moving with velocity $10\sqrt{3}\,m/s\,\hat{i}$ collides with a particle of mass $m_2 = 2m$ at rest. After collision m_1 comes to rest and m_2 breaks into two equal parts such that one part has velocity 10 m/s $\hat{j}$ then find the angle the velocity vector of other part makes with x-axis in degrees.

Ans. **30**

Sol. $\vec{p}_f = \vec{p}_i$

$M \times 10\hat{j} + m\vec{v} = m \times 10\sqrt{3}\ \hat{i}$

$\vec{v} = 10\ \sqrt{3}\ \hat{i} - 10\hat{j}$

23. A planet is revolving around sun in elliptical orbit. Maximum & minimum distance of planet from sun are respectively 1.6×10^{12} m and 6×10^{10} m. Find minimum speed if maximum speed of planet is 8×10^4 m/s?

(1) 3×10^4 m/s (2) 3×10^3 m/s (3) 8×10^3 m/s (4) 4×10^4 m/s

Ans. **(3)**

Sol. $L = m\, v_{max}\, r_{min} = m\, v_{min} \times r_{max}$

$\therefore\ 8 \times 10^4 \times 6 \times 10^{10} = v_{min} \times 1.6 \times 10^{12}$

$\therefore\ v_{min} = 3 \times 10^3$ m/s

24. In L-C-R series circuit at resonance, power dissipated in circuit, (in kW) will be , if peak value of voltage is 250 V and resistance is 8 Ω.

Ans. 4

Sol. $P = \dfrac{V_{rms}^2}{R} = 3.9 \times 10^3$ kW = 4 kW

25. Ratio of wave-length of first line and third line of Balmer series, is $\dfrac{x}{10}$ then value of x is.

Ans. 15

Sol. $\dfrac{1}{\lambda} = RZ^2\left[\dfrac{1}{2^2} - \dfrac{1}{n^2}\right]$

first line $[3 \to 2] \Rightarrow \dfrac{1}{\lambda_1} = RZ^2\left[\dfrac{1}{2^2} - \dfrac{1}{3^2}\right] = RZ^2\left[\dfrac{5}{36}\right]$

3rd line $[5 \to 2] \Rightarrow \dfrac{1}{\lambda_2} = RZ^2\left[\dfrac{1}{2^2} - \dfrac{1}{5^2}\right] = RZ^2\left[\dfrac{21}{100}\right]$

$$\frac{\lambda_1}{\lambda_2} = \frac{\frac{36}{5}}{\frac{100}{21}} = \frac{36}{5} \times \frac{21}{100} = 1.512 = \frac{x}{10}$$

x = 15.12

26. If a EM wave traveling in vacuum in y-direction has magnetic field $\vec{B} = 8 \times 10^{-8}\ (\hat{k})$. Then value of electric field $\vec{E}$ is:

(1) $24(\hat{i})$ (2) $24(-\hat{i})$ (3) $2.6 \times 10^{-16}(-\hat{i})$ (4) $2.6 \times 10^{-16}(-\hat{i})$

Ans. **(2)**

Sol. $E_0 = B.C$

$E_0 = 8 \times 10^{-8} (3 \times 10^8) = 24$

direction of wave travelling is in $\vec{E} \times \vec{B}$ so $(-\hat{i}) \times \hat{k} = +\hat{j}$

27. A conductor of length L and area of cross section A and resistivity ρ is connected to a battery of voltage V, the current measured is I. What will be the value of current passing through an another conductor of length 2L and area $\frac{A}{2}$ of same resistivity and connected with same voltage V.

(1) I (2) 4I (3) $\frac{I}{4}$ (4) 2I

Ans. **(3)**

28. **Coming soon.**

29. **Coming soon.**

30. **Coming soon.**