MADE EASY

GATE 2025

Computer Science & IT Shift-2

Memory based **Questions** & **Solutions**

Exam held on
01/02/2025 (Afternoon Session)

Corporate Office: 44-A/1, Kalu Sarai, New Delhi-110016
MADE EASY Centers: • Delhi • Hydrabad • Bhopal • Jaipur • Pune • Kolkata
9021300500
www.madeeasy.in

SECTION - A GENERAL APTITUDE

Q.1 Bird : Nest : Bee : ____

(a) Hive
(b) Kennel
(c) Lair
(d) Hammock

Ans. (a)

Bee : Hive
Dog : Kennel
Lair : Wild animal

End of Solution

Q.2

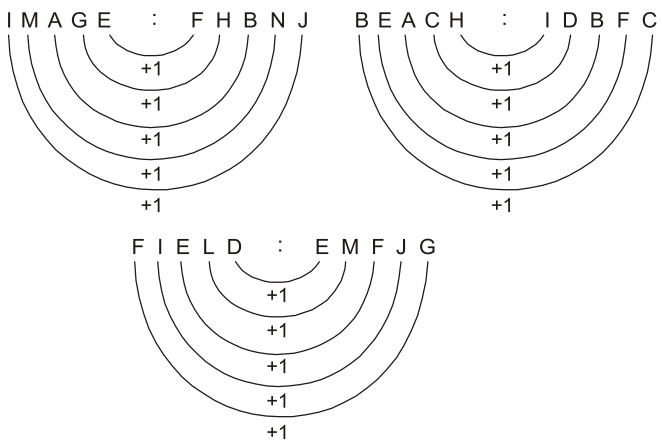

If IMAGE and FIELD are coded as FHBNJ and EMFJG then for BEACH is

(a) JGIBC
(b) IDBFC
(c) CEADD
(d) IBCEC

Ans. (b)

End of Solution

Q.3 $Pe^x = Qe^{-x}$, then the value of P and Q is if x is real.

(a) $P = Q = 0$
(b) $P = 1,\ Q = 1$
(c) $P = 1,\ Q = -1$
(d) $P = -1,\ Q = 1$

Ans. (a)

$$Pe^x = Qe^{-x}$$

(d) $\frac{P}{Q} \neq 0$

(b) $P = 1,\ Q = 1$ is not possible

(c) $P = 1,\ Q = -1$ is not possible.

End of Solution

Q.4

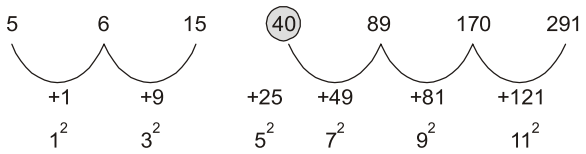

Look at this series:

5, 6, 15, ____?____, 89, 170, 291

What number should come in place of?

Ans. (40)

End of Solution

Q.5

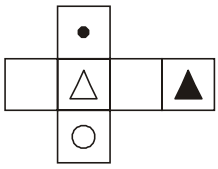

Result not possible after folding it.

(a) 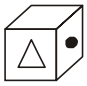

(b) 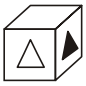

(c) 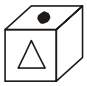

(d) 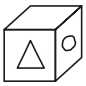

Ans. (b)

End of Solution

■■■■

MADE EASY

ANNOUNCING

FOUNDATION COURSES for ESE 2026 & GATE 2026

The foundation batches are taught comprehensively which cover the requirements of all technical-syllabus based examinations.

- Classes by experienced & renowned faculties.
- Comprehensive & updated study material.
- Exam oriented learning ecosystem.
- Concept practice through workbook solving.
- Efficient teaching with comprehensive coverage.
- Similar teaching pedagogy in offline & online classes.
- Systematic subject sequence and timely completion.
- Regular performance assessment through class tests.

Commencement Dates :

Offline Batches at Delhi
18 Feb 2025

Teaching Hours

GATE Exclusive
- CE, ME : 950 to 1000 Hrs.
- EE : 800 to 850 Hrs.
- EC, IN, CS : 650-700 Hrs.

GATE + ESE
- CE, ME, EE, EC: 1200-1250 Hrs.

Live-Online Batches
Evening : 18 Feb (All)
Morning : 27 Feb (CE)

Teaching Hours

GATE Exclusive
- CE, ME, EE : 750 to 800 Hrs.
- EC, IN, CS : 650-700 Hrs.

GATE + ESE
- CE, ME, EE, EC : 1050 to 1100 Hrs.

More batches to be announced in Mar, Apr, May 2025

Note : Courses with SES (State Engineering Services) are also available.

Low Cost EMI Facility Available | **Admissions Open**

Delhi Centre : 44-A/1, Kalu Sarai, Near Hauz Khas Metro Station, New Delhi-110016 • Ph: 9021300500

MADE EASY Centres : Delhi | Bhopal | Hyderabad | Jaipur | Kolkata | Pune

www.madeeasy.in

SECTION - B TECHNICAL

Q.6

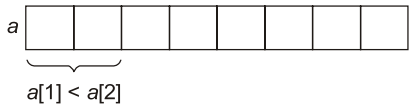

How many comparisons required to find the element which is not the maximum for given n distinct elements array.

(a) $2n - 1$
(b) 1
(c) $\frac{3n}{2} - 2$
(d) $n - 1$

Ans. (b)

End of Solution

Q.7 How many number of nodes in T, that exactly two children for the tree with n nodes? [Each node 0 or 2 childs]

(a) $\frac{(n-1)}{2}$
(b) $\frac{(n+1)}{2}$
(c) $\frac{n}{2}$
(d) $\frac{(n-2)}{2}$

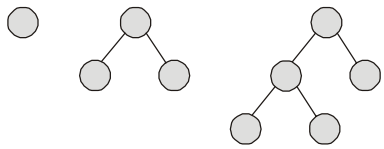

Ans. (a)

Number of nodes (n)	Number of nodes of degree 2
1	0
3	1
5	2
n	$\frac{n-1}{2}$

End of Solution

Q.8 What is Time complexity to find peak element in Array of n elements with elements increased order and followed by elements in decreasing order?

(a) $\theta(n)$
(b) $\theta(1)$
(c) $\theta(\log n)$
(d) $\theta(\log \log n)$

Ans. (c)

	1	2	3	4	5	6	7	8	9	10
a	4	6	8	10	12	15	18	12	8	7

Use binary search

```
low = 1; high = n;
while (low ≤ high)
{
    m = (low + high)/2;
    if (a[mid − 1] < a[mid] < a[mid + 1])
        low = k
    else if (a[mid − 1] > a[mid] > a[mid + 1])
        high = mid − 1;
    else if (a[mid − 1] < a[mid] > a[mid + 1])
        return (mid);
}
```

End of Solution

Q.9 Consider A, B, C, D, E attributes of relations R_1, R_2 with FD sets

R_1 : {D → E, EA → B, EB → C}

R_2 : {A → B, B → D, C → A}

Which is/are correct?

(a) R_1 is in 3NF
(b) R_1 is not in 3NF
(c) R_2 is in 3NF
(d) R_2 is not in 3NF

Ans. (b, d)

R_1 : {D → E, EA → B, EB → C} <u>AD</u> $(AD)^+$ = {ADEBC} 1NF but not in 2NF

R_2 : {A → B, B → D, C → A} <u>CE</u> $(\underline{CE})^+$ = {CEABD} 1NF but not in 2NF

R_2(ABCD) <u>C</u>

{A → B, B → D, C → A}

2NF but not 3NF.

End of Solution

Q.10 Link state routing and distance vector routing protocol Bellman Ford and Dijkstra matched

(a) Link state - Bellman Ford
(b) Link state - Dijkstra
(c) DVR - Bellman Ford
(d) DVR - Dijkstra

[MSQ]

Ans. (b, c)

End of Solution

Q.11 Calculate the total number of fragment and last payload.
Payload : 7488 Bytes
MTU : 1500 B

(a) 6, 116
(b) 6, 88
(c) 6, 92
(d) 5, 88

Ans. (b)
6 fragments
Last payload = 88 Bytes

End of Solution

Q.12 Frame length = 3000 bits
Bandwidth (BW) = 2000 bps
Pd = 100 ms
Find efficiency (%) = ?
Using stop and wait ARQ protocol.

Ans. (88.23%)

$$TT = \frac{3000 \text{ bits}}{2000 \text{ bits/sec}} = \frac{3}{2}$$

$$LU = \frac{\frac{3}{2}}{\frac{3}{2} + 2 \times 100 \times 10^{-6}} \times 100\%$$

$$= \frac{3}{3.4} \times 100\% = 0.8823 = 88.23\%$$

End of Solution

Q.13 IPv4 packet has protocol field "x". The number of "x" cannot be assigned to

(a) IGMP
(b) ICMP
(c) RIP
(d) OSPF

Ans. (c)

End of Solution

Q.14 Consider two level cache organization with a respective hit ratios of 90% and 80% having the respective access times of 1 ns and 10 ns. Main memory access time is 100 ns. What is the average memory access time.

Ans. (4)

$$T_{avg} = H_1T_1 + (1 - H_1)H_2(T_2 + T_1) + (1 - H_1)(1 - H_2)H_3(T_3 + T_2 + T_1)$$
$$= (0.9 \times 1) + (1 - 0.9)\,0.8\,(10 + 1) + (1 - 0.9)(1 - 0.8) + (100 + 10 + 1)$$
$$= 0.9 + 0.88 + 2.22 = 4 \text{ ns}$$

End of Solution

Q.15 Consider 5 stage pipeline with a respective delays of 150 ns, 250 ns, 250 ns, 160 ns and 170 ns. Buffer delay used between the stages have a delay of 10 ns. Execution time of 1000 instructions in the pipeline is _____. (in μsec)

Ans. (261.04)

$$K = 5$$
$$n = 1000 \text{ (finite)}$$
$$t_p = \max(\text{Stage Delay} + \text{Buffer Delay})$$
$$= 260 \text{ ns}$$
$$ET = (K + n - 1)t_p$$
$$= (5 + 1000 - 1)\,260 \text{ ns}$$
$$= 261040 \text{ ns}$$
$$= 261.04\ \mu\text{sec}$$

End of Solution

Q.16 Included in instruction set architecture?

(a) Number of registers
(b) Clock cycle time or CPU clk frequency
(c) Number of cache levels
(d) Cache size

[MSQ]

Ans. (a, b)

Here, cache design is not considered in the ISA.

End of Solution

Q.17 Consider cache index of 12 bits and 4 bit tag size main memory and cache memory size in (KB) respectively _____?

Ans. (64)

$$\text{CM size} = 2^{\text{index}} \text{ cells}$$
$$= 2^{12} \text{ cells}$$
$$= 4 \text{ K cells}$$
$$= 4 \text{ KB}$$
$$\text{MM size} = 2^{\text{address}} \text{ cells}$$
$$= 2^{16} \text{ cells}$$
$$= 64 \text{ K cells}$$
$$= 64 \text{ KB}$$

End of Solution

Q.18

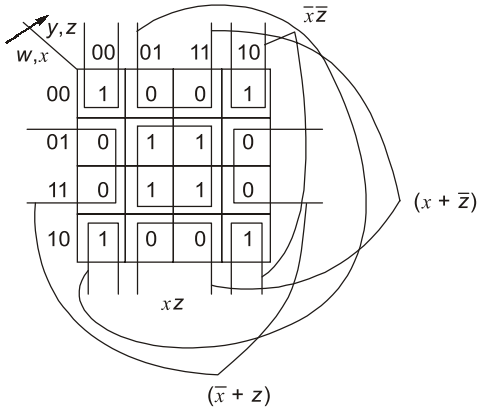

A Boolean function $f(w, x, y, z)$ is shown in the following K-map.

wx \ yz			
1	0	0	1
0	1	1	0
0	1	1	0
1	0	0	1

Which of the following option is/are correct expression/expressions for Boolean function $f(w, x, y, z)$?

(a) $xz + \bar{x}\bar{z}$
(b) $\bar{x}z + x\bar{z} + x$
(c) $(\bar{x}z)(x + \bar{z})$
(d) $(x + \bar{z})(\bar{x} + z)$

Ans. (a, d)

$$f(w, x, y, z) = xz + \overline{x}\overline{z}$$
$$f(w, x, y, z) = (x + \overline{z})(\overline{x} + z)$$

End of Solution

Q.19

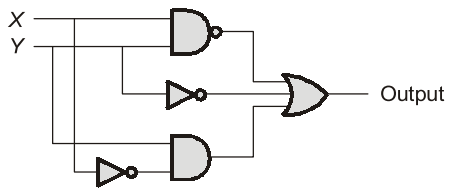

The output expression of the given digital circuit is

(a) $x + y$
(b) $\overline{x} + y$
(c) $\overline{xy}$
(d) $x + \overline{y}$

Ans. (c)

$$\text{Output} = \overline{xy} + \overline{y} + \overline{x}y$$
$$= \underbrace{\overline{x} + \overline{y} + \overline{y} + \overline{x}}\,y$$
$$= \overline{x} + \overline{y} = \overline{xy}$$

End of Solution

MADE EASY

Foundation Courses for

ESE 2026 | GATE 2026

Tablet Course

- Pre-loaded full fledged recorded course
- Android OS based 10.5 inch Samsung tablet
- Internet access does not required
- Classes by senior faculties
- Validity: 2 Years
- Learn at your own pace
- Tablet is reusable for normal purpose after validity expires

Recorded Course

- Recorded Course
- Full fledged holistic preparation
- Classes by senior faculties
- Lectures can be watched anytime/ anywhere
- Courses are accessible on PC & Mac desktops/laptops/android/ iOS mobile devices.
- Learn at your own pace
- Validity: 1 year
- Internet connection required

Teaching Hours

GATE Exclusive
- CE, ME, EE : 800 to 900 Hrs.
- EC, IN, CS, CH : 650-700 Hrs.

GATE + ESE
- CE, ME, EE, EC : 1100 to 1200 Hrs.

GATE + SES-GS
- CE, ME, EE : 1150 to 1250 Hrs.
- EC, IN, CS, CH : 950-1050 Hrs.

GATE + ESE + SES-GS
- CE, ME, EE, EC : 1450 to 1550 Hrs.

Note : State Engineering Services Examination.
- The course is offered with a validity options of 1 year and 2 years.

Low Cost EMI Facility Available

Admissions open

For online courses, download the MADE EASY PRIME app now

Android | iOS

Delhi Centre : 44-A/1, Kalu Sarai, Near Hauz Khas Metro Station, New Delhi-110016 • Ph: 9021300500

MADE EASY Centres : Delhi | Bhopal | Hyderabad | Jaipur | Kolkata | Pune

www.madeeasyprime.com

Q.20 In a 4-bit ripple counter, time period of the wave form at last FF is 64 μs. The clock frequency of ripple counter in kHz, _____

Ans. (250)

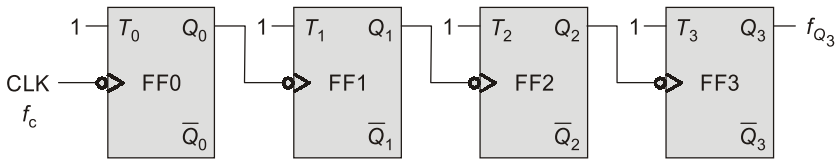

$$f_{Q_3} = \frac{f_c}{2^4} = \frac{f_c}{16}$$

$$\frac{1}{T_{Q_3}} = \frac{1}{T_c \times 16}$$

$$T_c = \frac{T_{Q_3}}{16} = \frac{64\ \mu s}{16} = 4\ \mu s$$

$$f_c = \frac{1}{4\ \mu s}$$

$$f_c = \frac{1000}{4} \times 10^3 = 250\ \text{kHz}$$

End of Solution

Q.21 If matrix $A = \begin{bmatrix} 1 & 2 \\ 2 & -1 \end{bmatrix}$ then A^8 is

(a) $\begin{bmatrix} 625 & 0 \\ 625 & 0 \end{bmatrix}$

(b) $\begin{bmatrix} 625 & 0 \\ 0 & 625 \end{bmatrix}$

(c) $\begin{bmatrix} 0 & 125 \\ 125 & 0 \end{bmatrix}$

(d) $\begin{bmatrix} 125 & 0 \\ 125 & 0 \end{bmatrix}$

Ans. (b)

$$A^2 = \begin{bmatrix} 1 & 2 \\ 2 & -1 \end{bmatrix}\begin{bmatrix} 1 & 2 \\ 2 & -1 \end{bmatrix} = \begin{bmatrix} 5 & 0 \\ 0 & 5 \end{bmatrix}$$

$$A^8 = \left[A^2\right]^4 = \begin{bmatrix} 5 & 0 \\ 0 & 5 \end{bmatrix}^4$$

$$= \begin{bmatrix} 625 & 0 \\ 0 & 625 \end{bmatrix}$$

End of Solution

Q.22 If $\int_1^x t \ln t \, dt = \frac{1}{4}$; then the value of x is

(a) e
(b) $\sqrt{e}$
(c) e^2
(d) $e - 1$

Ans. (b)

$$\int_1^x t \ln t \, dt = \frac{1}{4}$$

$$\ln t \frac{t^2}{2} - \int \frac{1}{t} t^2 = \frac{1}{4}$$

$$\left[\ln t \cdot \frac{t^2}{2} - \frac{t^2}{4}\right]_1^x = \frac{1}{4}$$

$$\left[\ln x \cdot \frac{x^2}{2} - \frac{x^4}{4}\right] + \frac{1}{4} = \frac{1}{4}$$

$$\ln x = \frac{1}{2}$$

$$x = e^{1/2} = \sqrt{e}$$

End of Solution

Q.23 LU - decomposition P = LU

(a) If P is singular matrix, then only one of the diagonal element of L or U is 0
(b) If P^{-1} exists then L and U both must be invertible.
(c) If P^{-1} exists then L or U must be invertible.
(d) None of these

Ans. (a, b)

(a)
$$|P| = 0$$
$$|LU| = 0$$
$$|L| = 0, \ |U| = 0$$

(b)
$$|P| = |LU| \neq 0$$
$$|L| \cdot |U| \neq 0$$
$$|L| \neq 0 \text{ and } |U| \neq 0$$

L^{-1} exists, U^{-1} exists

End of Solution

Q.24 $L^2 = L^{-1}$, $M = L^8$, $N = L^2$
$|M - N| = ?$

Ans. (4)

$$|L^8 - L^2| = |L^2\ L^2\ L^2\ L^2 - L^2|$$
$$= |L^2\ L^2\ L^{-1}\ L^{-1} - L^2|$$
$$= |0| = 0$$

End of Solution

Q.25

Process	Arrival time	Burst time
P_1	0	10
P_2	1	13
P_3	2	6
P_4	8	9

Using SRTF algorithm.
Find average turn around time _____?

Ans. (19)

Process	A.T.	B.T.	C.T.	T.A.T.
P_1	0	10	16	16
P_2	1	13	38	37
P_3	2	6	8	6
P_4	8	9	25	17

Gantt Chart:

P_1	P_3	P_1	P_4	P_2

0 2 8 16 25 38

Average Turn Around Time $= \dfrac{16+37+6+17}{4} = \dfrac{76}{4} = 19$

End of Solution

Q.26 Consider the following C program:

```
int g(int n) {
    return(n + 10);
}
    int f(int n) {
        return g(n * 2);
}
int main( ) {
    int sum, n;
    sum = 0;
    for (n = 1, n < 3; n ++)
        sum += g(f(n));
    printf("%d", sum);
        return 0;
```

Ans. (46)

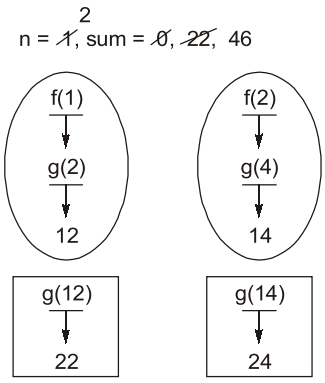

End of Solution

Q.27 Consider the following C program:

```
in a;
int arr[ ] = {30, 50, 10};
int *ptr = & arr[0] + 1;
a = *ptr;
(*ptr)++;
ptr = ptr + 1
printf("%d", a + *ptr + arr[1]);
```

Ans. (111)

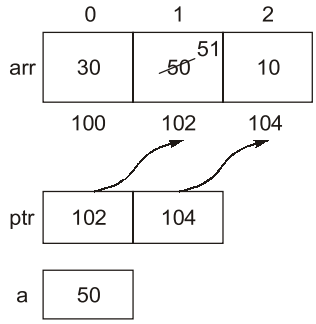

50 + 10 + 51 = 111

End of Solution

Q.28 In a BST with elements 10, –4, 15, 13, 20, 5, 16, 19
Find the number of edges from 19 to root node?

Ans. (4)

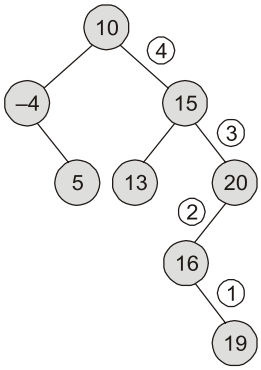

Number of edges from 19 to root node = 4.

End of Solution

MADE EASY PUBLICATIONS

POSTAL Packages

- CSE
- ESE
- GATE
- UPPSC-AE
- SSC-JE
- RRB-JE

Our Postal Book Packages cater to the needs of college-going students, working professionals, and individuals unable to join classroom courses. These books, offered by MADE EASY, are designed to be compact, comprehensive, and easily understandable. We have put our efforts to ensure error-free content, incorporating smart and shortcut techniques specifically tailored for solving numerical problems.

Revised and updated study materials

Helpline : 8860378004

Salient Features of Postal Study Package

- Complete syllabus coverage aligned with latest pattern/syllabus.
- Detailed theory and practice exercises.
- Latest and updated study material
- Step by step solutions
- Ample no. of practice questions with PYQs.
- Emphasis on technical and non technical sections both.
- Subject-wise theory objective and conventional practice sets.
- Proven track record of student success.

For online purchase, Visit : www.madeeasypublications.org

For offline purchase, visit in-person at any MADE EASY center.
Books will be sent to your provided address.

Note 1 : Books are usually sent in two or more packages.
Note 2 : Current Affairs for ESE will be sent 1 month prior to the examination.

Address : 44-A/4, Kalu Sarai, Near Hauz Khas Metro Station, New Delhi-110016

9021300500 **www.madeeasypublications.org**

Q.29 Consider the following program:

```
#include <stdio.h>
void stringcopy(char *s, char *t) {
    while(*t) {
        *s++ = *t++;
    }
}
int main( )
{
    char a[ ]="@#Hello World!";
    stringcopy (a, a + 2);
    printf("%s", a);
    return 0;
}
```

(a) Hello World!
(b) d!Hello World!
(c) Hello World!d!
(d) Hello World!d

Ans. (c)

	H	e	l	l	o	W	o	r	l	d	!			
	0	1	2	3	4	5	6	7	8	9	10	11	12	13
a	@	#	H	e	l	l	o	w	o	r	l	d	!	/∘
	100	101	102	103	104	105	106	107	108	109	110	111	112	113

s	t
~~100~~	~~102~~
~~101~~	~~103~~
~~102~~	~~104~~
~~105~~	~~106~~
~~107~~	~~108~~
~~109~~	~~110~~
~~111~~	112
113	

End of Solution

Q.30 Match the following:

List-I	List-II
1. CFL	(a) Closed under Union
2. Recursive language	(b) Not closed under complement
3. Regular language	(c) Closed under intersection

Ans. 1 → (b), 2 → (a), (c), 3 → (a), (c)

1 → (b),
2 → (a), (c),
3 → (a), (c)

End of Solution

Q.31 Let G_1, G_2 are CFGs and R is a regular language then which of the following is decidable?

(a) Is $L(G_1) = \phi$?
(b) Is $L(R) = \phi$?
(c) Is $L(G_1) \cap L(G_2) = \phi$?
(d) Is $L(G_1) = L(G_2)$?

[MSQ]

Ans. (a, b)

(a) Emptiness of CFG is decidable.
(b) Emptiness of regular language is decidable
(c) Disjointness of CFLs is undecidable.
(d) Equivalence of CFLs is undecidable.

End of Solution

Q.32 Which of the following is accepted by DPDA?

(a) Regular
(b) CFL
(c) Decidable language
(d) Language accepted by NPDA

Ans. (a)

DPDA accepts DCFL and regular languages.

End of Solution

Q.33 Consider the following grammar:

S → bdc | Abc | bd | bAc

A → d

Which of the following is true?

(a) LALR (b) CLR

(c) SLR (d) None of these

Ans. (d)

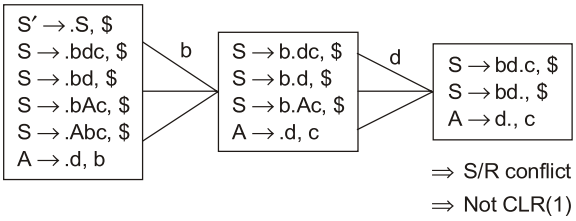

Not CLR(1) ⇒ Not LALR(1)

⇒ Not SLR(1)

Answer is option (d).

End of Solution

Q.34 F is set of f^n : {1 to n} to {0, 1} such that every element in F, $\forall x$, $f(x) \le g(x)$, then

(a) Let F is poset (b) Let F is lattice

(c) Let F is equivalence (d) Let F is symmetric

[MSQ]

Ans. (a, b)

$$\forall x,\ f(x) \le g(x)$$

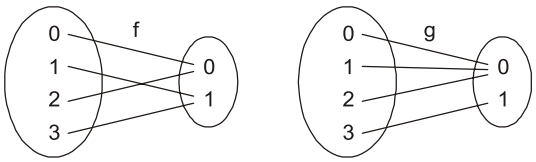

Example: Let $n = 3$

f : {(0, 0), (1, 1), (2, 0), (3, 1)} g : {(0, 0), (1, 0), (2, 0), (3, 1)}

$f(x) \le g(x) \Rightarrow R(\le) = \{(0, 0), (0, 0), (1, 1)\}$

We know that, '≤' is a reflexive, antisymmetric and transitive

∴ '≤' is a poset.

We know that, if R = ≤, for every every number of elements there exists a lub and glb.

∴ it is a lattice.

Hence it is a poset and lattice.

End of Solution

■■■■

Check Your Expected
Rank & GATE Score

by

MADE EASY
Rank Predictor

Once GATE releases the Response Sheet.

The link will be live
on the homepage of **www.madeeasy.in**
on the day of the response sheet release.